Elapsed time - one hour

Grade 1 Time Worksheet

Draw the clock hands to show the time it will be after one hour.

1.

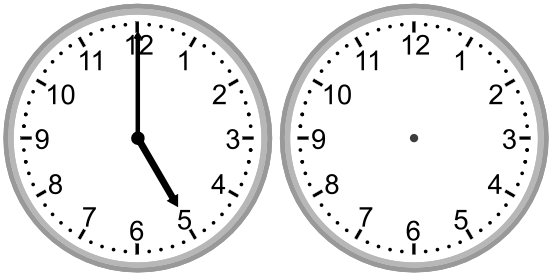

What time will it be in 1 hour 0 minutes?

2.

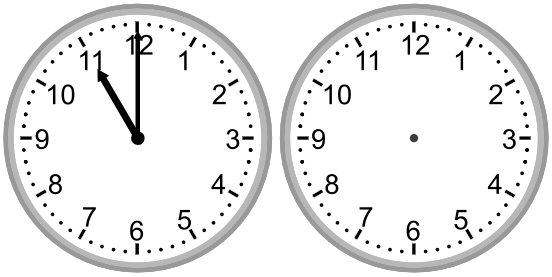

What time will it be in 1 hour 0 minutes?

3.

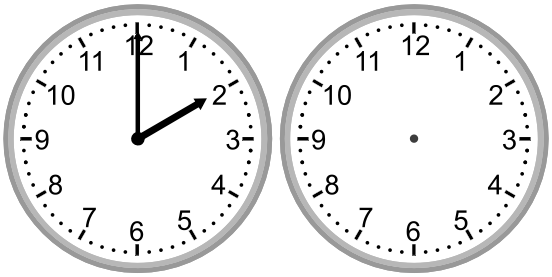

What time will it be in 1 hour 0 minutes?

4.

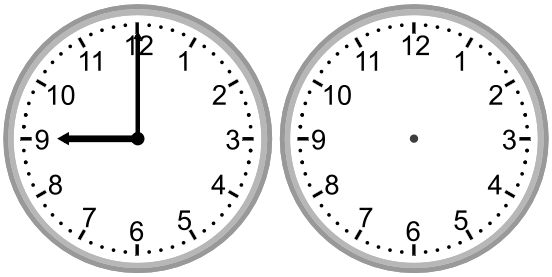

What time will it be in 1 hour 0 minutes?

5.

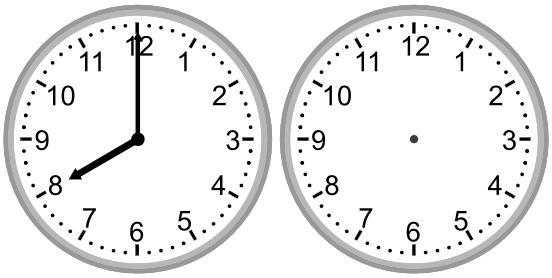

What time will it be in 1 hour 0 minutes?

6.

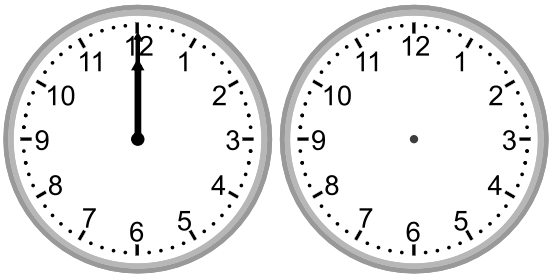

What time will it be in 1 hour 0 minutes?

REGENT STUDIES
Focused education on life's walk!
www.regentstudies.com

Elapsed time - one hour

Grade 1 Time Worksheet

Draw the clock hands to show the time it will be after one hour.

1.

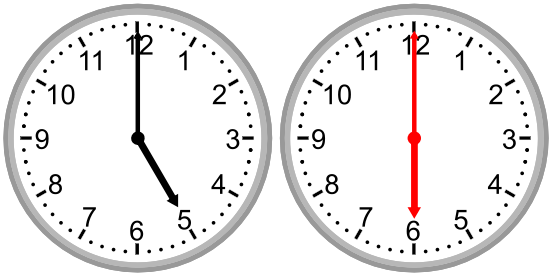

What time will it be in 1 hour 0 minutes?

2.

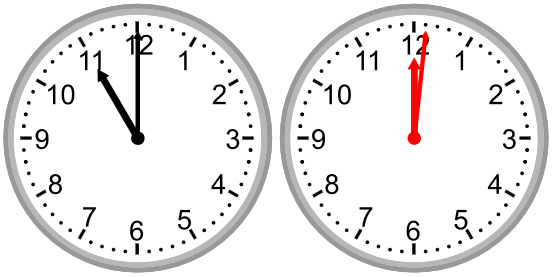

What time will it be in 1 hour 0 minutes?

3.

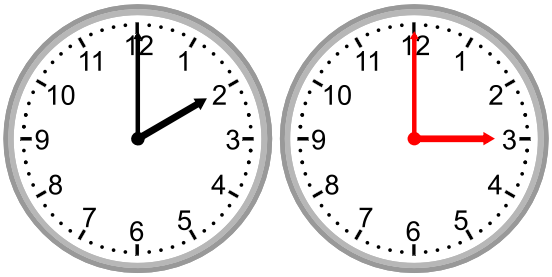

What time will it be in 1 hour 0 minutes?

4.

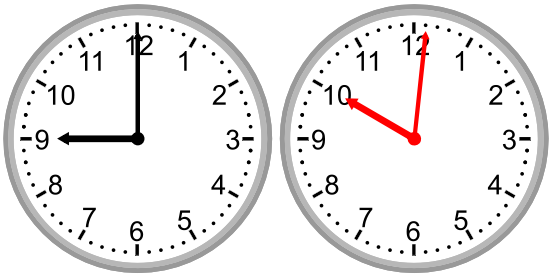

What time will it be in 1 hour 0 minutes?

5.

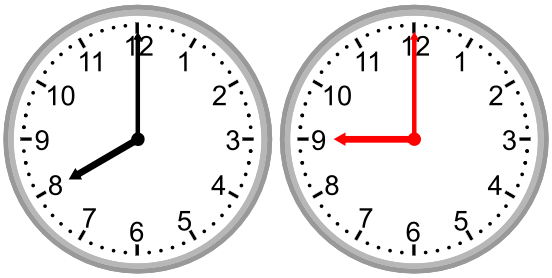

What time will it be in 1 hour 0 minutes?

6.

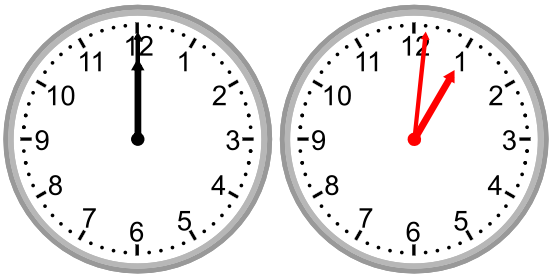

What time will it be in 1 hour 0 minutes?

REGENT STUDIES
Focused education on life's walk!
www.regentstudies.com